Maths - Arrays

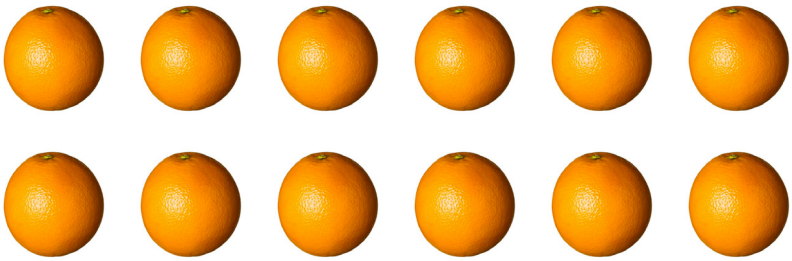

Circle each row of oranges.

How many rows are there? ☐

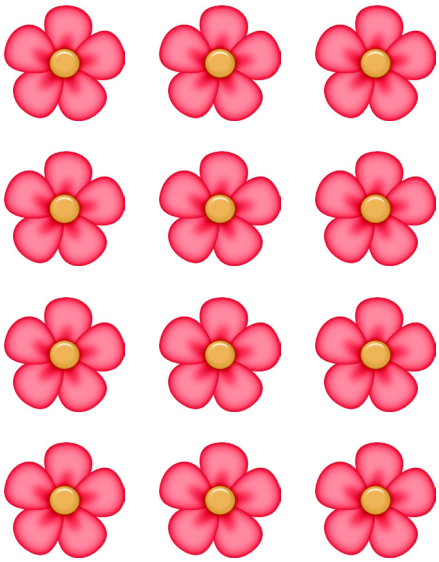

Circle each column of flowers.

How many columns are there? ☐

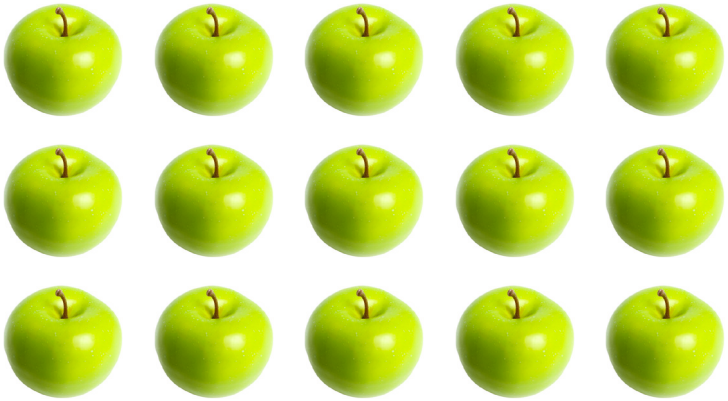

Look at this array of apples.

Complete the sentences.

There are ☐ apples in each row.

There are ☐ rows.

There are ☐ apples altogether.

There are ☐ apples in each column.

There are ☐ columns.

Maths - Making Doubles

Use the pictures to help you.

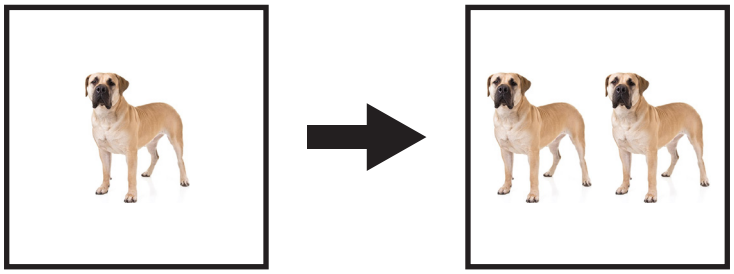

Double 1 is ☐

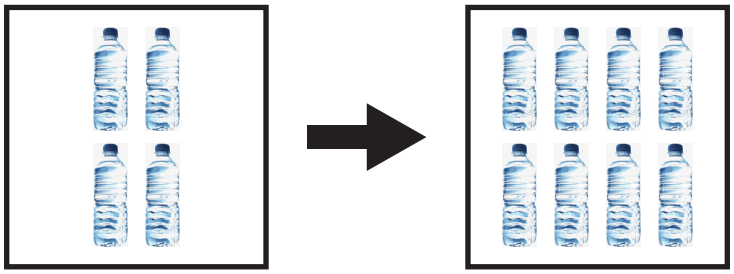

Double 4 is ☐

Match the doubles to the additions.

Double 6	2 + 2
Double 3	3 + 3
Double 5	5 + 5
Double 2	6 + 6

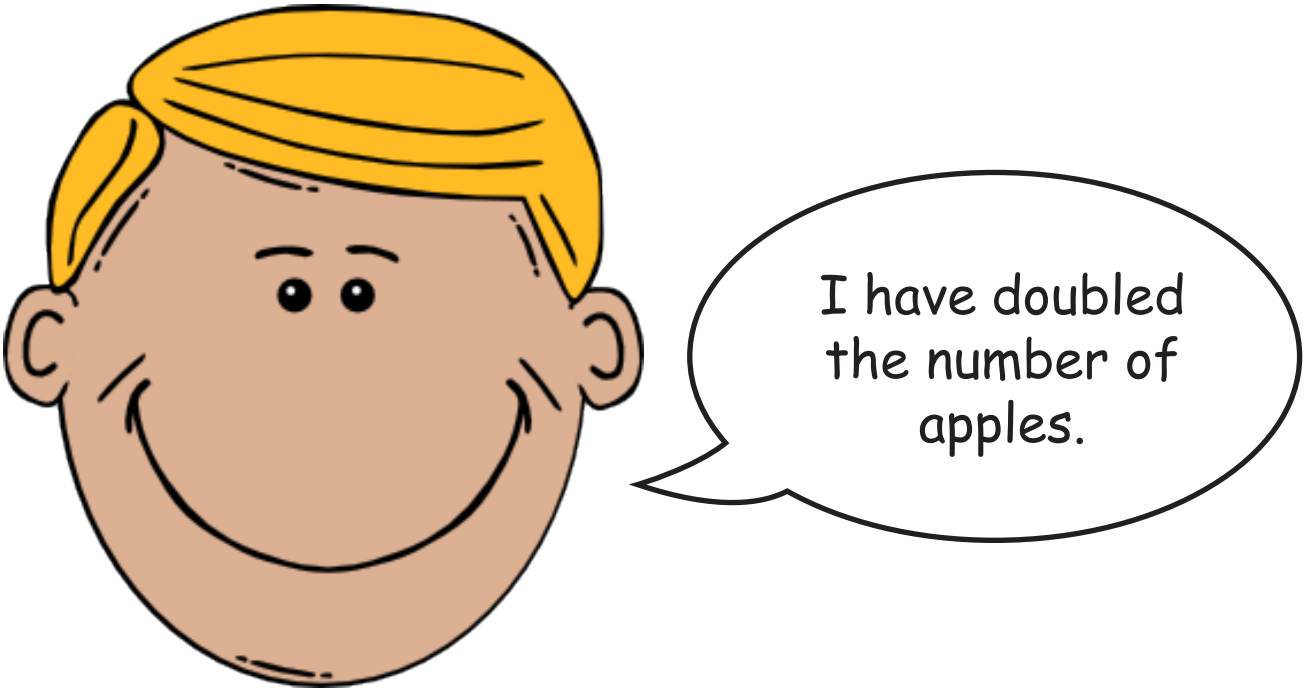

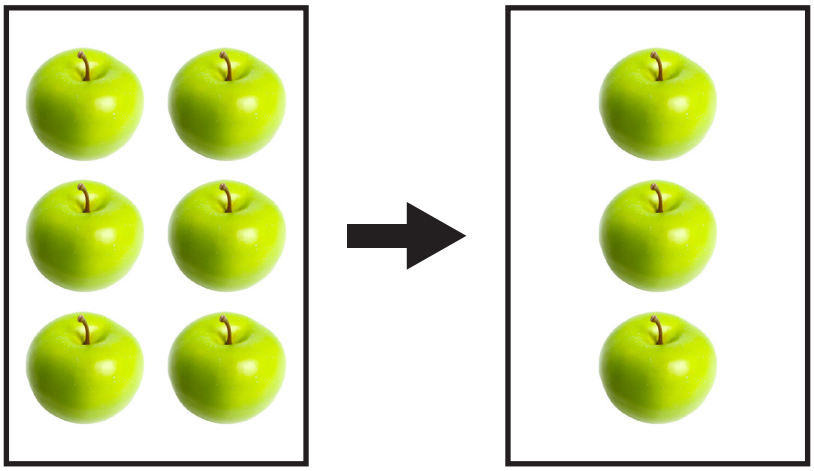

Do you agree?

☐ Yes ☐ No

Can you explain why?

_____

_____

_____

Maths - Making Equal Groups

Two children share some grapes.

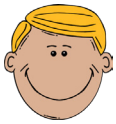
Child 1

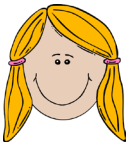
Child 2

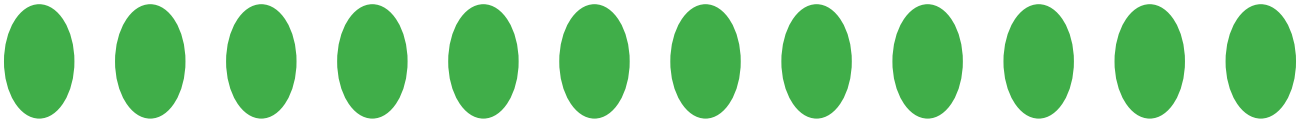

Draw lines to share the grapes equally.

How many grapes does each child have? ☐

Each child gets ☐ grapes.

☐ grapes shared equally is ☐

3 children share 15 cartons of apple juice equally.

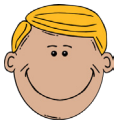
Child 1

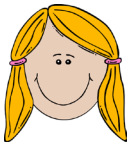
Child 2

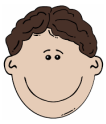
Child 3

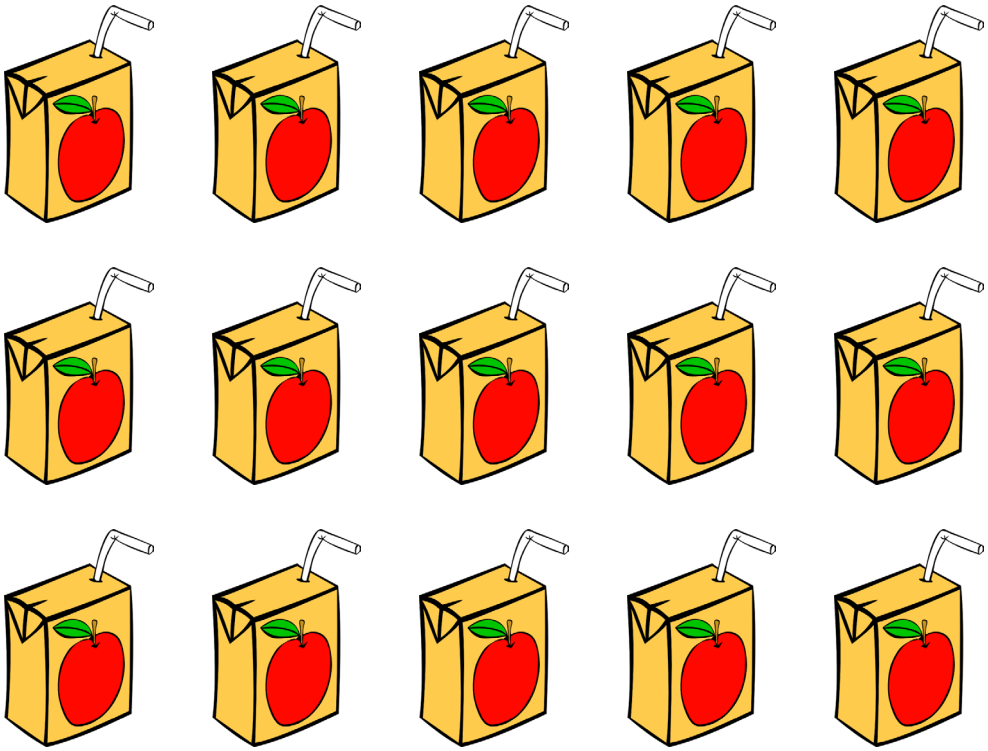

How many cartons of apple juice will each child get?